NEW JERSEY CENTER
FOR TEACHING & LEARNING

Middle School Mathematics (5169) Diagnostic Assessment

This diagnostic assessment is solely to help guide your decisions about which courses you should study to increase the likelihood of a successful outcome on the Praxis. The results on this assessment will not be used for any other purpose.

These questions represent our best judgement as to what is assessed on the Praxis exam and the last course in the sequence of NJCTL courses in which that topic is taught. Hence, if you do well on the questions from an early course, you can better focus your efforts on later courses.

To make this effective it is important that you **do not guess** on questions since if you get them correct by chance you may mislead yourself. Similarly, if you find you struggle or take an excessive amount of time to do a problem, you may be better served by leaving it blank since it would probably be worth learning that topic more thoroughly.

Since this assessment cannot thoroughly probe each aspect of a topic given its limited length, taking the above instructions to heart would give you a more informative result than by trying your best to maximize your score.

The questions are grouped such that the easier questions are at the beginning. Do not be discouraged if you find as you proceed through the test it becomes difficult to answer questions. That is simply providing you the information you need as to where you should begin the sequence of courses leading to taking the Praxis.

Name _____ **Date** _____

Number	Answer		Number	Answer		Number	Answer
1			26			51	
2			27			52	
3			28			53	
4			29			54	
5			30			55	
6			31			56	
7			32			57	
8			33			58	
9			34			59	
10			35			60	
11			36			61	
12			37			62	
13			38			63	
14			39			64	
15			40			65	
16			41			66	
17			42			67	
18			43			68	
19			44			69	
20			45			70	
21			46			71	
22			47			72	
23			48				
24			49				
25			50				

1. The band at the local high school is selling candy to raise money for their annual trip to Carnegie Hall. They paid $50 for the candy and are selling each candy bar for $1.25 each. How many candy bars does the band need to sell before they start making a profit?
   A. 30
   B. 40
   C. 20
   D. 25

2. Below is a list of numbers written in scientific notation.

   I. -2.1×10^2
   II. -7.8×10^3
   III. 9.2×10^{-2}
   IV. -6.5×10^{-3}

   What is their order from least to greatest?
   A. I, IV, II, III
   B. III, II, IV, I
   C. IV, III, I, II
   D. II, I, IV, III

3.

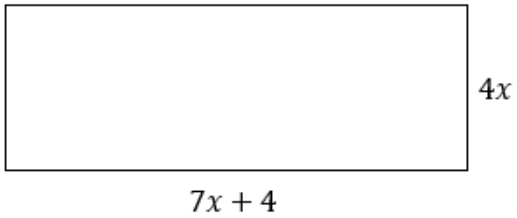

Which equation best represents the formula for the perimeter of the rectangle?
   A. $P = \frac{1}{2}(4x)(7x + 4)$
   B. $P = (4x)(7x + 4)$
   C. $P = 2(4x) + 2(7x + 4)$
   D. $P = (4x) + (7x + 4)$

4. Karin asked her classmates at lunch how they travel to school each morning. She created a table to record the results of her poll. If she brings the table to one of her teachers to choose a random student, what is the probability that they will select a student who rides in a car or bus?

   A. $\frac{9}{47}$
   B. $\frac{17}{47}$
   C. $\frac{21}{47}$
   D. $\frac{38}{47}$

Transportation Mode	Number of Students
Bike	3
Bus	21
Car	17
Walk	6

5. A father is trying to teach his baby boy how to wave. The father waves at him every 4 seconds. The son waves back at his father every six seconds. When will the father and son wave to each other at the same time?
   A. 24 seconds
   B. 12 seconds
   C. 6 seconds
   D. 18 seconds

6. Simplify: $162 \div [2(9 + 3^2)]$
   A. 4.5
   B. 3
   C. 972
   D. 5.4

7. During a semi-annual sale, a bedroom set is 25% off its original price of $2600. After the sale, the bedroom set can be purchased with a coupon for 15% off the sale price. What is the price of the bedroom set after the sale with a coupon?
   A. $1457.54
   B. $1521.35
   C. $1657.50
   D. $1725.35

8. Order the following rational numbers from greatest to least.

$$\left\{8.8, \frac{26}{3}, \sqrt{64}, 8\frac{2}{7}\right\}$$

   A. $8\frac{2}{7}, \frac{26}{3}, 8.8, \sqrt{64}$

   B. $8.8, \frac{26}{3}, 8\frac{2}{7}, \sqrt{64}$

   C. $\frac{26}{3}, \sqrt{64}, 8.8, 8\frac{2}{7}$

   D. $\sqrt{64}, 8\frac{2}{7}, \frac{26}{3}, 8.8$

9. Evaluate the expression if $a = -2$, $b = -4$, and $c = 13$.

$$\frac{3ac + b^2}{a + 3}$$

   A. -62
   B. -12.4
   C. 18.8
   D. -94

10. In high school, Jordan ran an average of 30,000 meters per week on the cross-country team. When he got to college, he focused on his training and ran an average of 60 kilometers a week. How much farther does Jordan now run each week in college than he did in high school?
    A. 300 km
    B. 3 km
    C. 30 km
    D. 60 km

11. On a map of South Carolina, Columbia and Myrtle Beach are about 8.4 inches apart. If the scale is 1 inch = 15 miles, how far apart are the two cities?
    A. 126 miles
    B. 179 miles
    C. 56 miles
    D. 252 miles

12. What is the value of x if $63 = \frac{3}{4}x + 9$?
    A. 96
    B. 40.5
    C. 72
    D. 54

13. If $f(x) = \frac{7x^2}{6x-9}$ for all $x \neq \frac{3}{2}$, what is the value of $f(-6)$?
    A. $\frac{28}{3}$
    B. $-\frac{28}{5}$
    C. -7
    D. $\frac{28}{5}$

14. Evaluate the expression: 4^{-3}
    A. 64
    B. $\frac{1}{64}$
    C. -64
    D. -12

15. Perform the indicated operation: $(4d^2 + 9) + (3d - 7) - (d^2 + d - 2)$
    A. $3d^2 + 2d + 4$
    B. $3d^2 + 4d + 4$
    C. $3d^2 + 4d$
    D. $5d^3$

16.

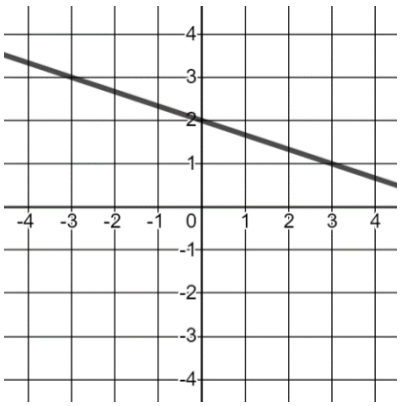

What is the slope of the line shown in the graph?

A. $\frac{1}{3}$

B. $-\frac{1}{3}$

C. 3

D. -3

17. Which set of ordered pairs represents y as a function of x?
A. $(3,-4),(3,-1),(7,8),(7,6)$
B. $(1,-5),(1,1),(1,5),(1,8)$
C. $(2,-5),(-3,1),(2,5),(7,8)$
D. $(1,3),(-2,6),(0,-5),(8,3)$

18. The stem and leaf plot below shows the weights (in pounds) of different packages shipped from a mailing center. What was the median of the package weights?
A. 39 lbs
B. 25 lbs
C. 11 lbs
D. 5 lbs

Stem	Leaf		
1	1	7	
2	3	5	
3	4	9	9

19. On the *xy*-plane, the *y*-intercept of a line is 6, and the *x*-intercept of a line is 3. Which equation represents this line?
A. $y = 6x + 3$
B. $3x + 6y = 0$
C. $y = -2x + 6$
D. $y = 3x + 6$

20. What is the range of the function $y = 2x^2 + 6x - 5$?
A. $\{y|y \neq -1.5\}$
B. $\{y|y \in \mathbb{R}\}$
C. $\{y|y \geq -1.5\}$
D. $\{y|y \geq -9.5\}$

21.

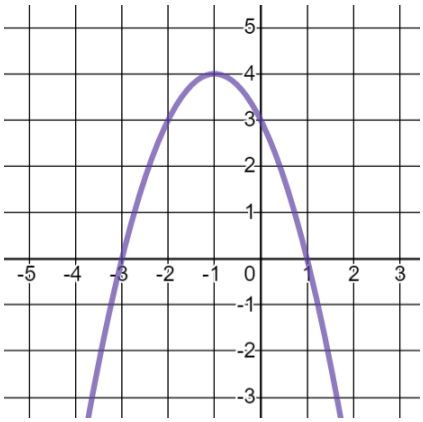

What are the roots of the function shown?
   A. $(-3,0)$ & $(3,0)$
   B. $(0,3)$ & $(-3,0)$
   C. $(1,0)$ & $(0,3)$
   D. $(1,0)$ & $(-3,0)$

22. What is the y-intercept of the function $4x - 5y = 20$?
   A. $(0,5)$
   B. $(0,4)$
   C. $(0,-5)$
   D. $(0,-4)$

23. At a garage sale Christina buys 4 shirts and 3 skirts for $13.30. Later, her sister Jenna buys 1 shirt and 2 skirts for $6.20. If the prices of the items were the same price all day, what was the cost of a shirt?
   A. $\$2.30$
   B. $\$3.90$
   C. $\$1.60$
   D. $\$10.80$

24. Let set $M = \{x, -5,\ 16,\ x,\ 8, -1,\ 0, -7,\ 8,\ 2,\ 9\}$. In set M, if x is 5 less than the highest numerical value present, what is the median of the set?
   A. 2
   B. 5
   C. 8
   D. 0

25. A cell phone company is coming out with a new cellular plan for a retirement village. This monthly plan would have a base rate for the phone and then only charge $\$0.50$ per text. Research has shown that seniors send less than 30 text messages per month, so this plan would be more cost effective for them. If this situation represents a function, what is the domain of the function?
   A. how many seniors are in the retirement village
   B. all nonnegative multiples of 0.5
   C. all rational numbers
   D. nonnegative integers less than 30

26. What are the point(s) of intersection for the graphs of $y = -x$ and $y = x^2$?
   A. $(-1,1)$& $(0,0)$
   B. $(1,1)$ & $(0,0)$
   C. $(1,-1)$& $(0,0)$
   D. $(-1,-1)$& $(0,0)$

27. What would $2a + b$ equal if we know that $4a + 1 = 21$ and $\frac{1}{3}b = 7$?
   A. -11
   B. 19
   C. 38
   D. 31

28.

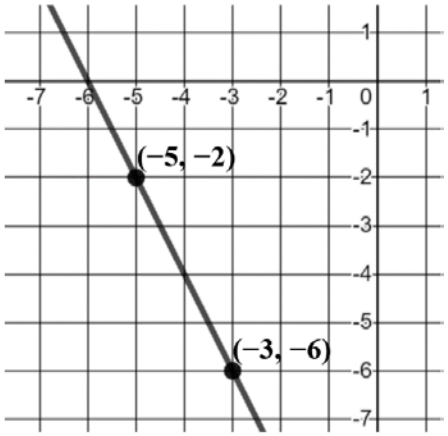

What is the equation of the line shown in this graph?
   A. $y = -2x - 12$
   B. $y = -2x + 12$
   C. $y = 2x - 12$
   D. $y = -4x - 12$

29. Francisco has $\$6.50$ to spend at the ice cream shop. A sundae costs $\$4.35$ plus $\$0.55$ per topping. Which of the following inequalities represents the possible amount of toppings that Francisco can order?
   A. $4.35 + 0.55t \leq 6.50$
   B. $4.35 + 0.55t \geq 6.50$
   C. $0.55 + 4.35t \leq 6.50$
   D. $4.35 + 6.50 < 0.55t$

30. A chemist needs a 20% acid solution for a certain test, but the supplier only ships a 15% solution and a 30% solution. Rather than pay a surcharge to have the supplier make a 20% solution, the scientist decides to mix the 15% solution with the 30% solution, to make their own 20% solution. The scientist needs 20 liters of the 20% acid solution. About how many liters of the 30% solution will the scientist need?
   A. 4.67 liters
   B. 15.33 liters
   C. 6.67 liters
   D. 13.33 liters

31. A new food truck company starts with a fleet of 54 trucks and adds 54 more trucks over its first three years. If the company's growth is represented by a linear function and it continues to grow at this rate, how many trucks will the company have at the end of the next 3 years (6 years after the company started)?
A. 54
B. 108
C. 162
D. 216

32. A new food truck company starts with a fleet of 54 trucks and adds 54 more trucks over its first three years. If the company's growth is represented by an exponential function and it continues to grow at this rate, how many trucks will the company have at the end of the next 3 years (6 years after the company started)?
A. 54
B. 108
C. 162
D. 216

33. Audra finds some dimes, nickels, and quarters as she empties the clothes out of her washing machine. She finds three fewer dimes than quarters and 6 more nickels than quarters. She finds a total of 33 coins. Which equation can be used to find how many quarters she found?
A. $q(q-3)(q+6)=33$
B. $(q-3)+(q+6)=33$
C. $q+q+q=33-(q-3)+(q+6)$
D. $q+(q-3)+(q+6)=33$

34. Factor this expression: $x^2+10x-24$
A. $(x+8)(x+3)$
B. $(x-12)(x+2)$
C. $(x+6)(x+4)$
D. $(x-2)(x+12)$

35. Ricky mows lawns on the weekend for some extra money. He charges an initial fee of $30 and then $10 per lawn. If Ricky changes his initial fee to $15, how would the graph of his fees change?
A. The starting point of the graph would increase
B. The starting point of the graph would decrease
C. The slope would decrease
D. The slope would increase

36. Which of the following represents the line of best fit for the given data?

A.

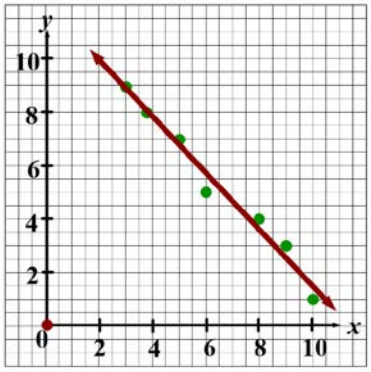

B.

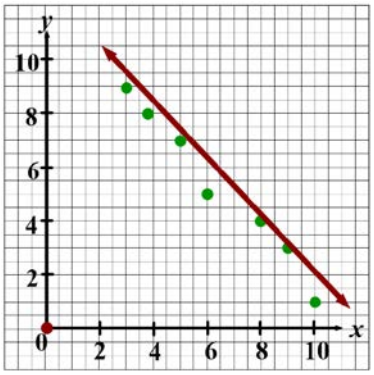

C.

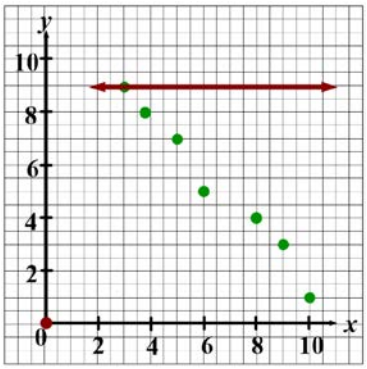

D.

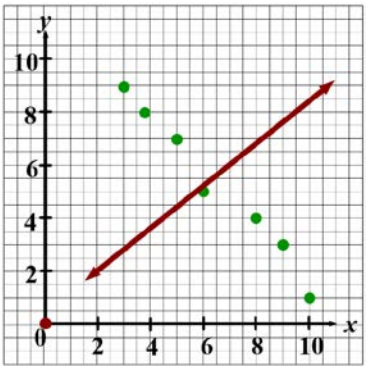

37. Which equation could represent the relationship shown in the table below?

A. $c = 5a \cdot b$
B. $c = 5a + 5b$
C. $c = a - 5b$
D. $c = 5a$

a	b	c
-3	1	-8
-2	2	-12
-1	3	-16
0	4	-20

38. Given this system of equations, what is $x^2 - y$?

A. 10
B. 8
C. 2
D. 4

$$\begin{cases} 2x - 3y = 9 \\ -5x + 2y = -17 \end{cases}$$

39. Triangle ΔABC is a triangle in the xy-plane with vertices at $A(-4,2)$, $B(0,6)$, and $C(3,2)$. What is the perimeter of ΔABC?

A. $4 + 3\sqrt{2}$
B. $12 + 2\sqrt{2}$
C. $4 + 4\sqrt{2}$
D. $12 + 4\sqrt{2}$

40.

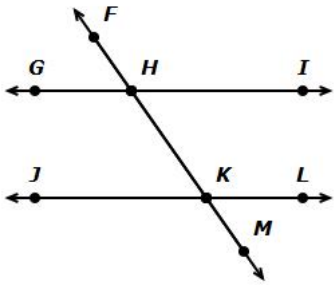

In this diagram, $\overleftrightarrow{GI}$ and $\overleftrightarrow{JL}$ are parallel. Which of the angles are alternate exterior angles?

A. $\angle JKH$ and $\angle IHK$
B. $\angle GHF$ and $\angle LKM$
C. $\angle JKH$ and $\angle FHI$
D. $\angle FHI$ and $\angle HKL$

41.

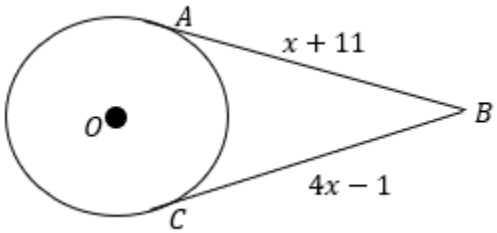

Find the value of *x* given that $\overline{AB}$ and $\overline{BC}$ are tangents to circle O.

A. $x = 3$
B. $x = 4$
C. $x = 2$
D. $x = -5$

42. ΔABC is a triangle in the xy-plane with vertices at $A(-4,2)$, $B(0,6)$, and $C(3,2)$. What is the perimeter of ΔABC?

A. $4 + 3\sqrt{2}$
B. $12 + 2\sqrt{2}$
C. $4 + 4\sqrt{2}$
D. $12 + 4\sqrt{2}$

43. In the coordinate plane, the coordinates of point C are (5, -6). What are the coordinates of C' after a reflection over $\boldsymbol{y = -x}$ followed by a translation of 5 units left and 2 units down?

A. (-1, 3)
B. (1, -7)
C. (-11, 3)
D. (11, -7)

44.

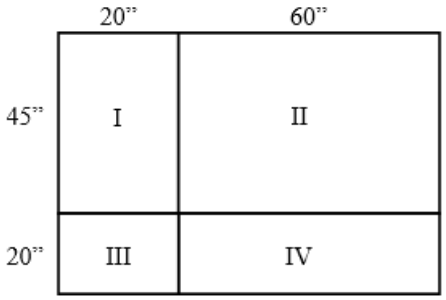

A dart hits the board. What is the probability that it will hit the board in region III?

A. $\frac{9}{52}$

B. $\frac{27}{52}$

C. $\frac{4}{13}$

D. $\frac{1}{13}$

45.

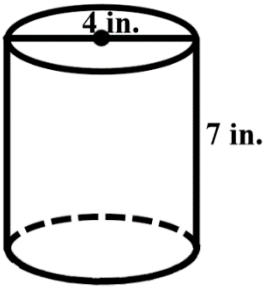

Charlie wants to make several containers like this one. He is going to cut them from a sheet of metal that has an area of 8000 in^2. Assuming that can be done so that there is no unused metal, about how many containers can he make?

A. 127
B. 70
C. 28
D. 39

46. Line $\boldsymbol{m}$ has an equation $y = -9x + 4$. Line $\boldsymbol{n}$ is parallel to line $\boldsymbol{m}$ and passes through the points (-6, 1) and (x, 19). What is the value of $\boldsymbol{x}$?
A. -7
B. -8
C. 8
D. -4

47. A triangle has three angles: $x°$, $(x + 6)°$, and $(5x + 6)°$. What is the measure of the smallest angle of the triangle?
A. $24°$
B. $126°$
C. $30°$
D. $60°$

48. At a certain time of day, a building is casting a shadow that is 9 meters long. At the same time, a man who is 2 meters tall, casts a shadow that is 0.3 meters long. How tall is the building?
A. $6\ m$
B. $135\ m$
C. $1.35\ m$
D. $60\ m$

49.

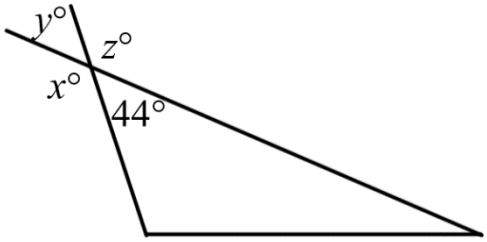

Find the degree value of y.
A. 44
B. 136
C. 180
D. 36

50.

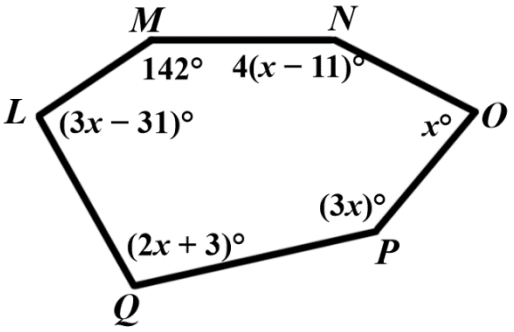

Polygon $LMNOPQ$ is a hexagon. What is the measure of the largest angle?
   A. $50°$
   B. $103°$
   C. $142°$
   D. $156°$

51.

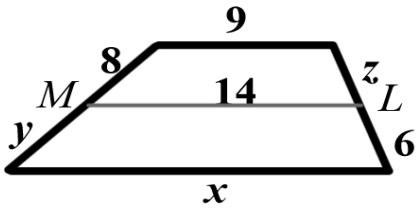

$\overline{ML}$ is the midsegment of the below trapezoid. What is the value of $x + y + z$?
   A. 23
   B. 33
   C. 42
   D. 47

52. Determine if the statement is always, sometimes, or never true: A rhombus is a square.
   A. Always
   B. Sometimes
   C. Never

53. If the radius of $\odot C$ measures 9.6 meters, what is the measure of its longest chord?
   A. 9.6 m
   B. 7.2 m
   C. 19.2 m
   D. Not enough information

54.

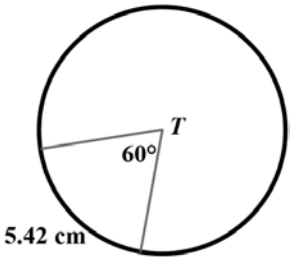

Find the circumference of $\odot T$.
   A. 32.52 cm
   B. 3.25 cm
   C. 27.1 cm
   D. 42.58 cm

55. A right square pyramid has a slant height of 4 feet and a base edge of 6 inches. What is the surface area of the pyramid?
   A. 216 square feet
   B. 4.25 square feet
   C. 84 square feet
   D. 48 square feet

56. What is the midpoint between (–8, 3) and (–4, –7)?
   A. (–6, 5)
   B. (–6, –2)
   C. (–12, –4)
   D. (6, –2)

#57-58:

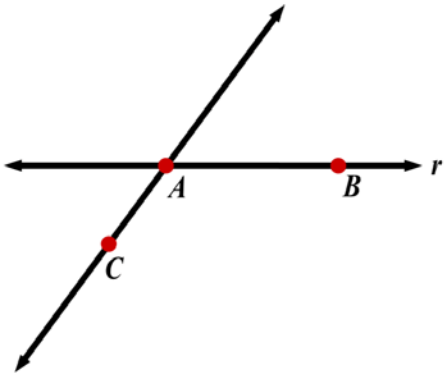

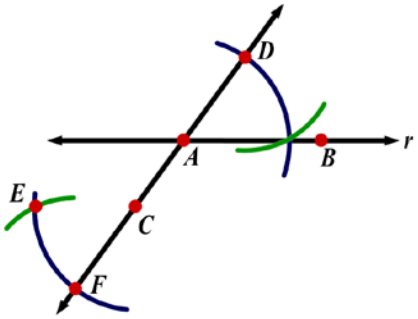

The diagram below shows line *r*, and point *C* not on line *r*. Also shown is $\overleftrightarrow{AC}$.

57. Consider the partial construction of a line parallel to *r* through point *C*. What would be the final step in the construction?
   A. Draw a line through points *D* and *E*.
   B. Draw a line through points *F* and *B*.
   C. Draw a line through points *C* and *E*.
   D. Draw a line through points *C* and *B*.

58. Once the construction is complete, which of the reasons listed could contribute to proving the validity of the construction?
   A. When two lines are cut by a transversal and the complentary angles are congruent, the lines are parallel.
   B. When two lines are cut by a transversal and the alternate exterior angles are congruent, the lines are parallel.
   C. Definition of an angle bisector
   D. Definition of a segment bisector

59.

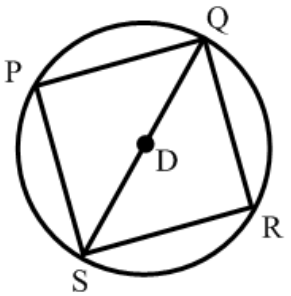

Square PQRS is inscribed in circle D. The area of circle D is 20.25π m^2. Find the perimeter of square PQRS.

A. 40.50 *m*

B. 25.46 *m*

C. 6.36 *m*

D. 12.73

60.

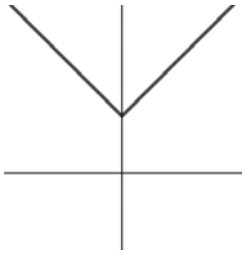

Which equation could represent the function shown in the graph to the right?

A. $y = |x| + 2$
B. $y = |x| - 2$
C. $y = x^2 - 2$
D. $y = -2x$

61. Which arithmetic property is illustrated below?

$$4 + (5 + 8) = (4 + 5) + 8$$

A. existence of an additive inverse
B. associative property of addition
C. commutative property of addition
D. distributive property

62.

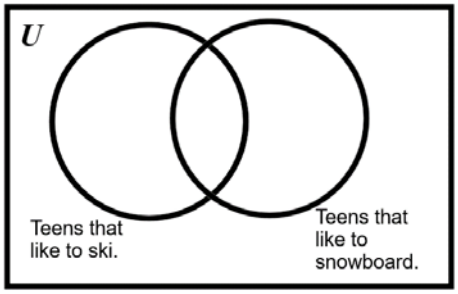

One hundred teens were surveyed. The survey found that 39 teens like to ski, 55 teens like to snowboard, and 16 teens like both. How many teens like to ski or snowboard?

A. 6
B. 22
C. 55
D. 78

63. Simplify: $-\frac{x-2}{6(x+3)} \div \frac{5(x-2)}{2(x^2-9)}$

A. $\frac{-(x^2-9)}{15(x+3)}$

B. $-\frac{(x-3)}{15}$

C. $\frac{(x-3)}{30}$

D. $\frac{1}{(x-3)}$

64. You and your friend are each adopting a new dog and go to the pet store to buy dog food. There are 9 brands of dry food, 5 brands of canned food, and 6 brands of pet snacks. What is the probability that you and your friend both choose canned food?
A. 25%
B. 5%
C. 6.25%
D. 50%

65. $F =$ the set of odd numbers that is greater than 6 but less than 22, and $G =$ the set of factors of 60. If $N(x)$ represents the number of members in a set X, which of the following relationships hold?
A. $N(F) = N(G)$
B. $N(F) > N(G)$
C. $N(F) < N(G)$
D. Not enough information is provided

66.

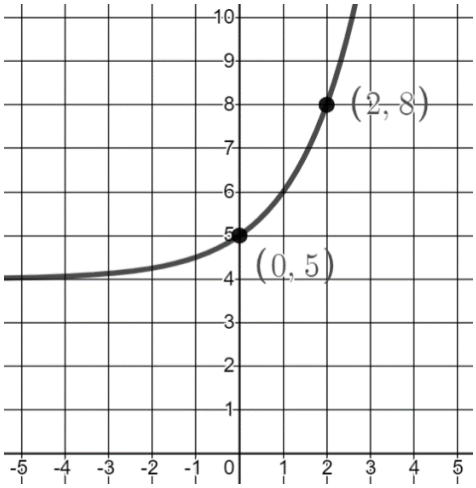

What is the equation of the function shown in the graph to the right?
A. $f(x) = 2^x - 4$
B. $f(x) = 2^x + 4$
C. $f(x) = 2^{x-4}$
D. $f(x) = 2^{x+4}$

67. The first three terms of a sequence are $\frac{1}{5}$, 1, and 5. What is the tenth term of this sequence?
A. $1{,}953{,}125$
B. $244{,}140{,}625$
C. $48{,}828{,}125$
D. $390{,}625$

68. Two dice are rolled. Rolling a double is when the same number occurs on both dice. What is the probability of rolling a double?
A. $\frac{3}{4}$
B. $\frac{1}{6}$
C. $\frac{1}{3}$
D. $\frac{5}{6}$

69.

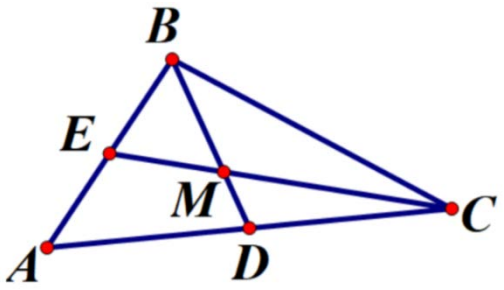

M is the centroid of ΔABC, and $BM = 21$. What is the length of the median $\overline{BD}$?
   A. $BD = 14$
   B. $BD = 7$
   C. $BD = 31.5$
   D. $BD = 20.5$

70. Rewrite the radical expression with rational exponents. $\sqrt[6]{8x^4y^{15}}$
   A. $2^{\frac{1}{2}}x^{\frac{2}{3}}y^{\frac{5}{2}}$
   B. $8^{\frac{1}{2}}x^{\frac{2}{3}}y^{\frac{5}{2}}$
   C. $2^2x^4y^{\frac{2}{5}}$
   D. $2x^{\frac{2}{3}}y^{\frac{5}{2}}$

71. In the state of Louisiana, random license plates are created by selecting 3 letters followed by 3 numbers, 0 through 9. How many license plates are possible?
   A. 12,654,720
   B. 15,600,000
   C. 17,576,000
   D. 45,697,600

72.

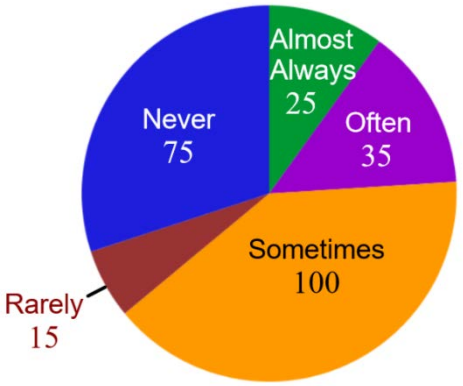

The circle graph to the right represents the results of a survey of 250 teens who were asked how often they share music with their parents using their online Apple/Google library. What is the measure, in degrees, of the central angle for the sector representing the teens who sometimes share music with their parents?
   A. $50.4°$
   B. $100°$
   C. $108°$
   D. $144°$

Score Analysis

Number	Answer	Student	% Correct by Course
1	B		6401 Pre-Algebra
2	D		
3	C		
4	D		
5	B		
6	A		
7	C		
8	B		
9	A		
10	C		
11	A		
12	C		

Number	Answer	Student	% Correct by Course
13	B		6403 Algebra I
14	B		
15	A		
16	B		
17	D		
18	B		
19	C		
20	D		
21	D		
22	D		
23	C		
24	C		
25	D		
26	A		
27	D		
28	A		
29	A		
30	C		
31	C		
32	D		
33	D		
34	D		
35	B		
36	A		
37	C		
38	A		

Number	Answer	Student	Remarks	% Correct by Course
39	B			6405 Geometry
40	B			
41	B			
42	D			
43	B			
44	D			
45	B			
46	B			
47	A			
48	D			
49	A			
50	D			
51	B			
52	C			
53	C			
54	A			
55	B			
56	B			
57	C			
58	B			
59	B			

Number	Answer	Student	% Correct by Course
60	A		6411 MS Capstone & Praxis Prep
61	B		
62	D		
63	B		
64	C		
65	C		
66	B		
67	D		
68	B		
69	C		
70	A		
71	C		
72	D		